COLEGIO NAHUELCURA MACHALÍ

Guía n°4: Área y volumen

NOMBRE: _____ CURSO: _____ FECHA: _____

I. CALCULA EL ÁREA Y VOLUMEN DE CADA FIGURA.

	Área	Volumen
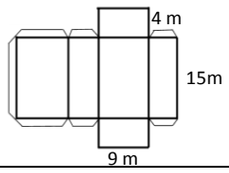		
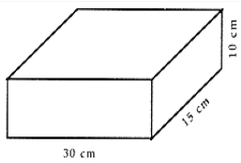		
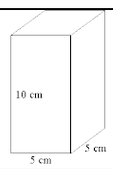		
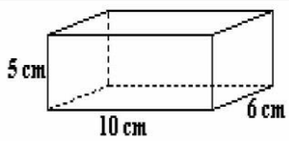		
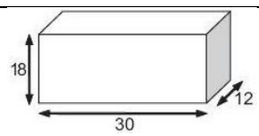		
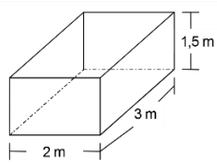		
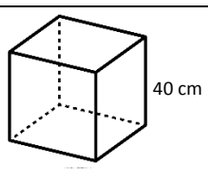		
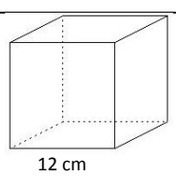		
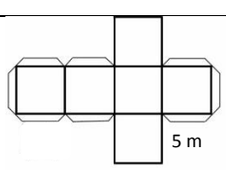		
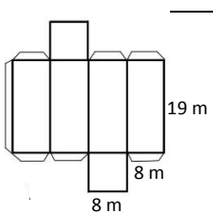		